STIRLING TUITION

**51 (Venn-Number Work) Paper 1 Name: _____**

**1.**

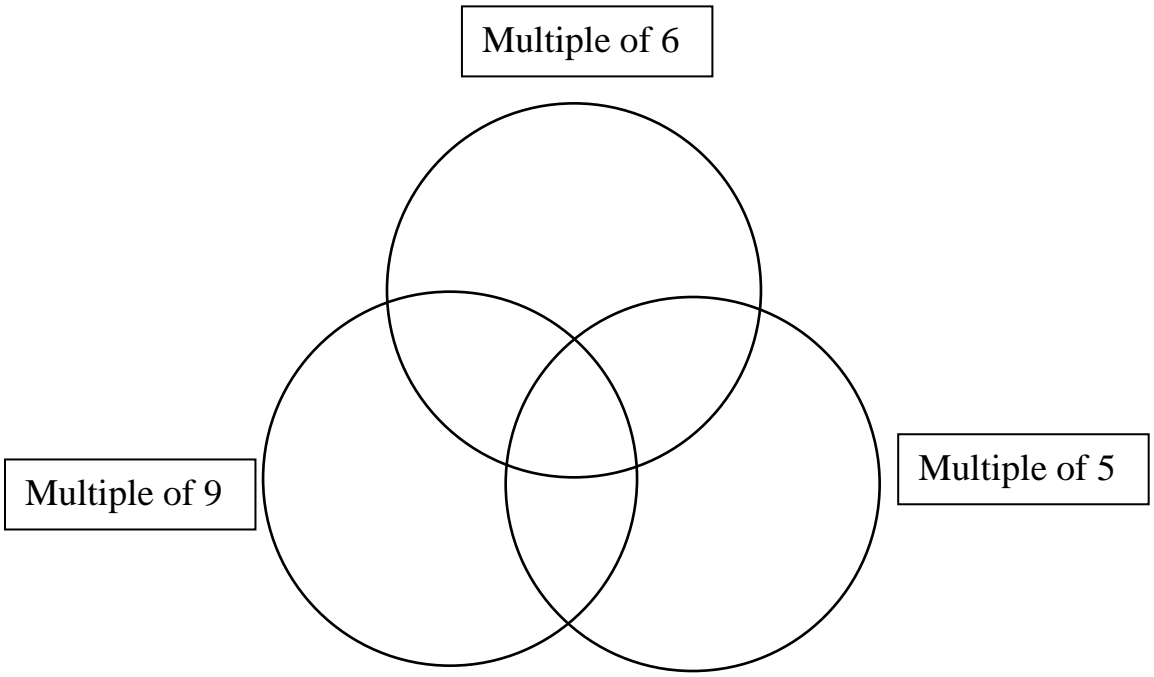

a) Look at the numbers below. Put them in the correct areas of the Venn diagram.

**6 9 10 18 30**

b) Look again at the Venn diagram in **Q1 a)**. Can you think of a number **between 1 and 50** that would go in the **section between the Multiple of 9 and the Multiple of 5** of the Venn diagram? Write your answer in the space below.

_____

Copyright © StirlingTuition.com. No part of this paper may be photocopied, modified or otherwise reproduced without prior written permission.

**2.**

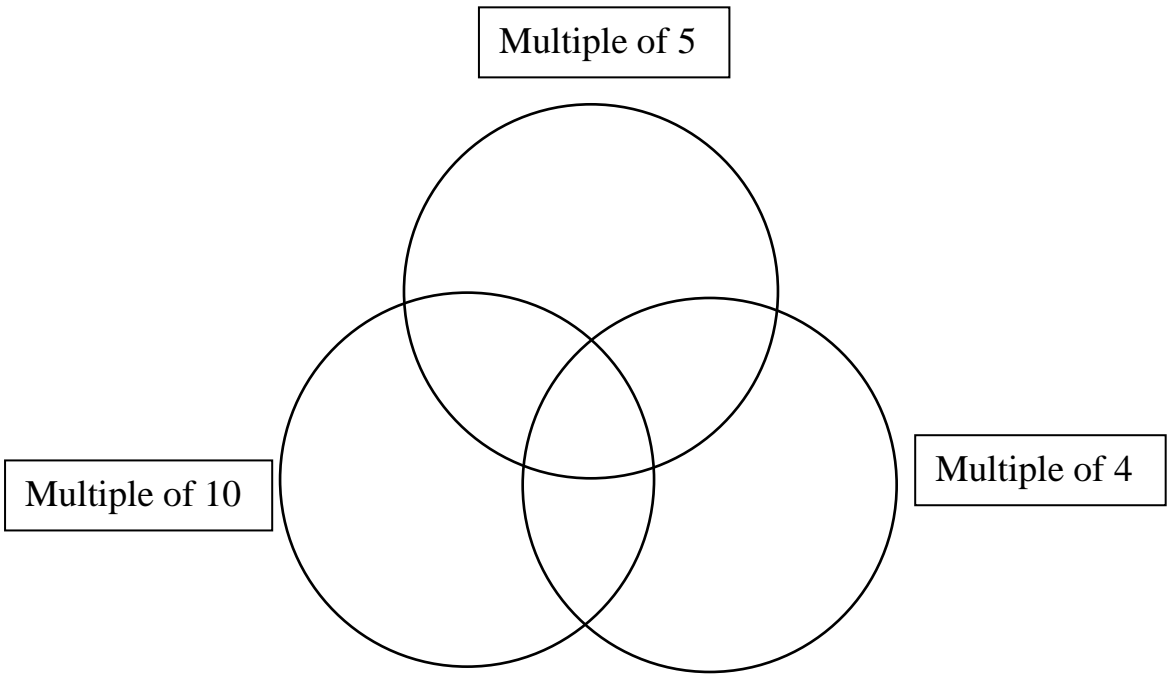

a) Look at the numbers below. Put them in the correct areas of the Venn diagram.

**4 5 10 24**

b) Look again at the Venn diagram in **Q2 a)**. Can you think of a number **between 30 and 60** that would go in the **middle section** of the Venn diagram? Write your answer in the space below.

_____

Copyright © StirlingTuition.com. No part of this paper may be photocopied, modified or otherwise reproduced without prior written permission.

**3.**

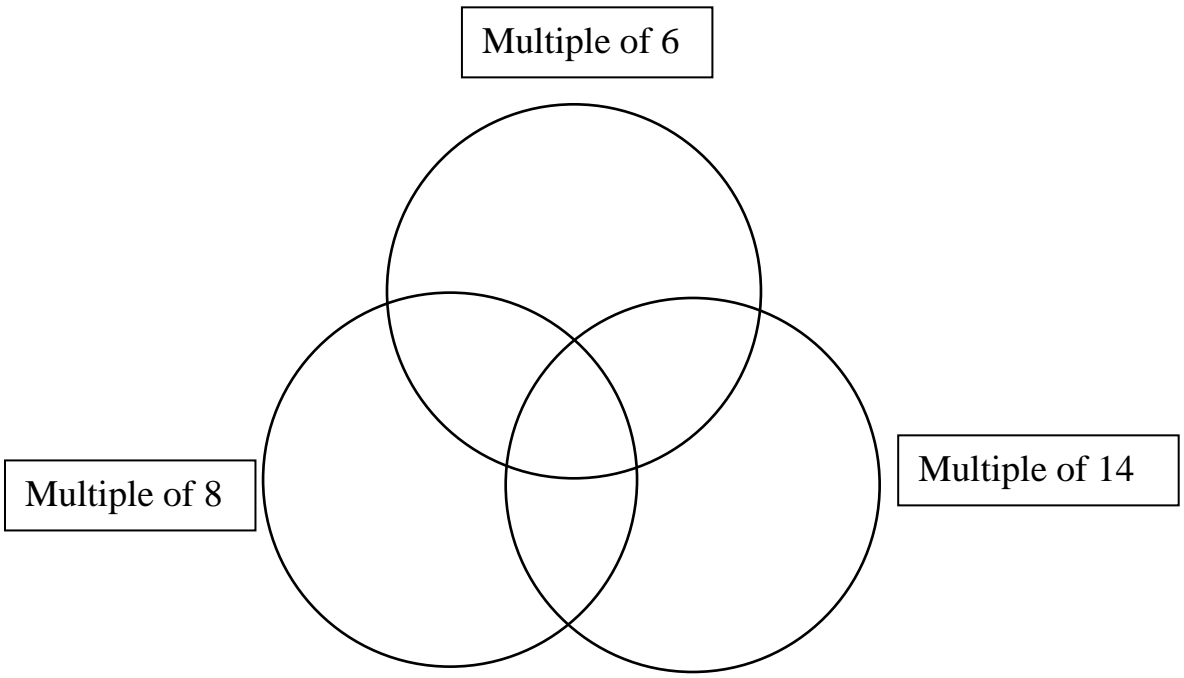

a) Look at the numbers below. Put them in the correct areas of the Venn diagram.

**6 8 14 18 24 28**

b) Look again at the Venn diagram in **Q3 a)**. Can you think of a number **between 1 and 50** that would go in the **section between the Multiple of 6 and the Multiple of 14** of the Venn diagram? Write your answer in the space below.

_____

Copyright © StirlingTuition.com. No part of this paper may be photocopied, modified or otherwise reproduced without prior written permission.

**4.**

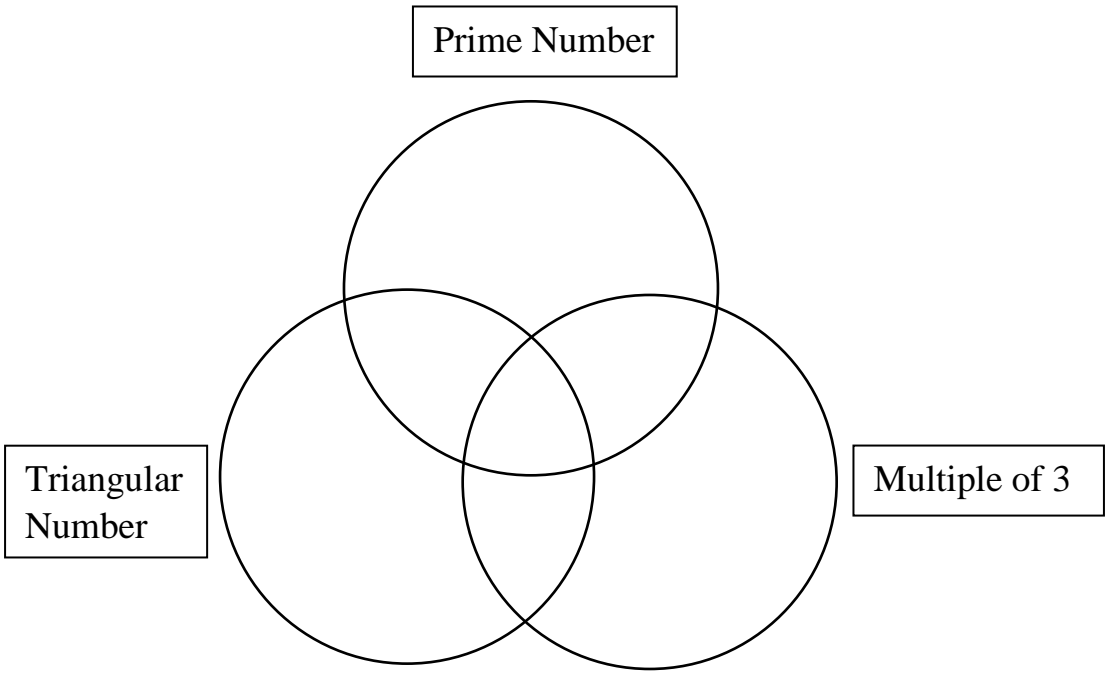

a) Look at the numbers below. Put them in the correct areas of the Venn diagram.

**1 2 4 5 6**

b) Look again at the Venn diagram in **Q4 a)**. Can you think of a number **between 1 and 20** that would go in the **middle section** of the Venn diagram? Write your answer in the space below.

_____

Copyright © StirlingTuition.com. No part of this paper may be photocopied, modified or otherwise reproduced without prior written permission.

**5.**

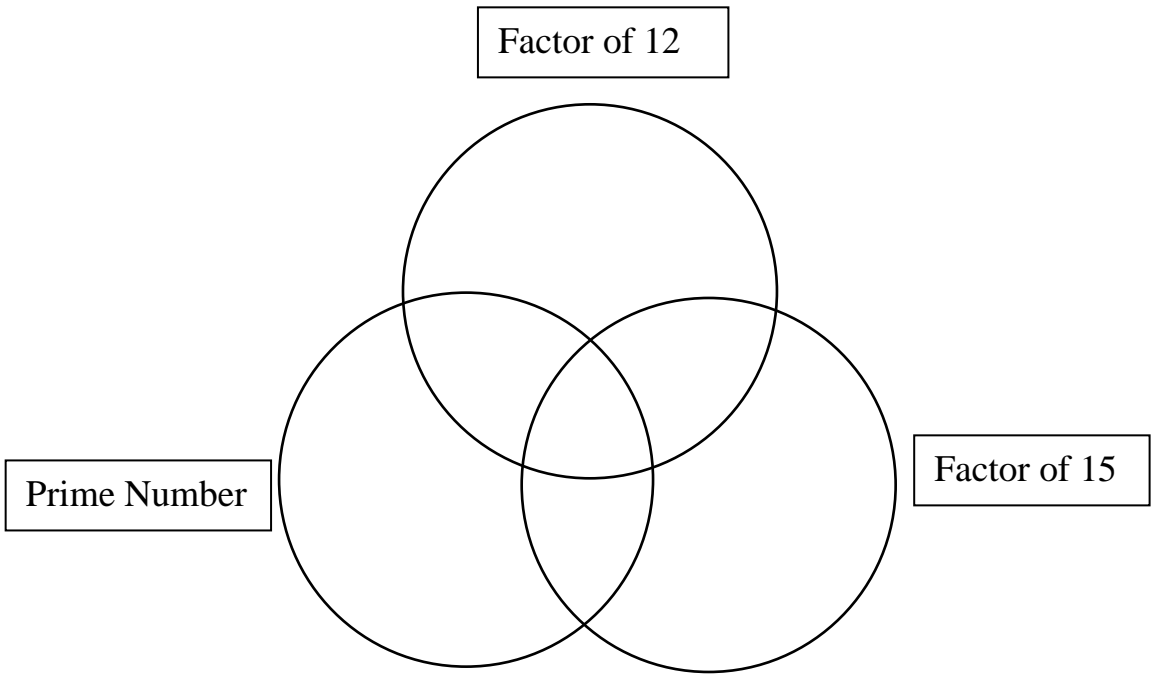

a) Look at the numbers below. Put them in the correct areas of the Venn diagram.

**2 4 5 7 10**

b) Look again at the Venn diagram in **Q5 a)**. Can you think of a number that would go in the **middle section** of the Venn diagram? Write your answer in the space below.

_____

Copyright © StirlingTuition.com. No part of this paper may be photocopied, modified or otherwise reproduced without prior written permission.

**6.**

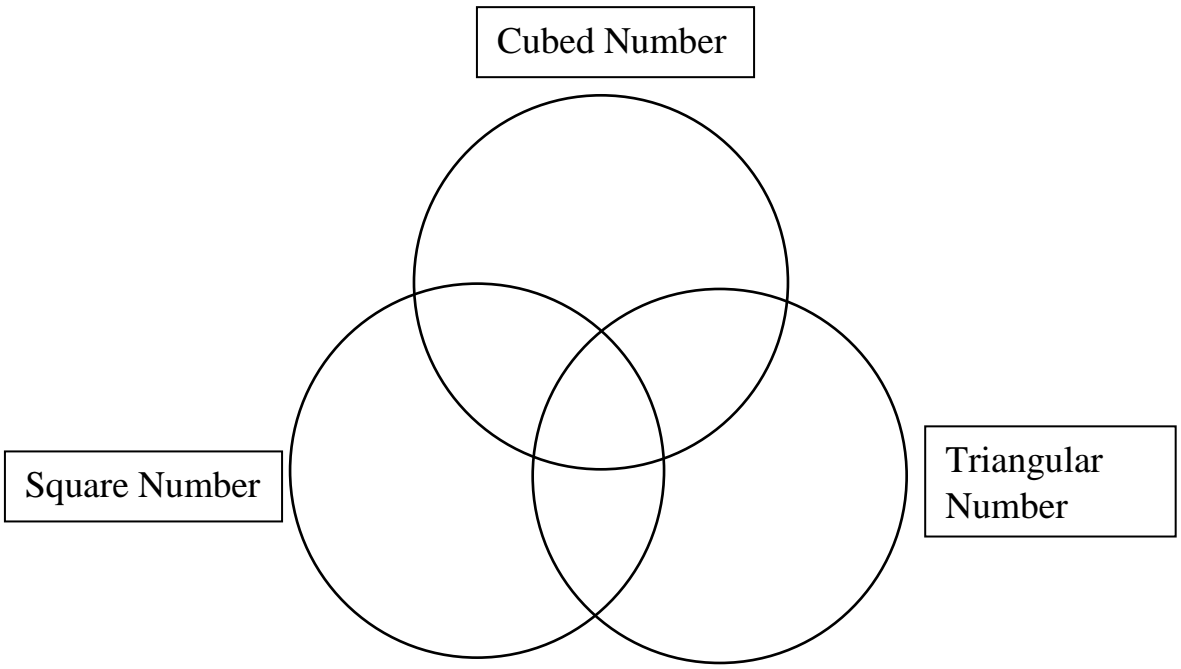

a) Look at the numbers below. Put them in the correct areas of the Venn diagram.

**4 6 8 15 16**

b) Look again at the Venn diagram in **Q6 a)**. Can you think of a number **between 0 and 30** that would go in the **middle section** of the Venn diagram? Write your answer in the space below.

_____

Copyright © StirlingTuition.com. No part of this paper may be photocopied, modified or otherwise reproduced without prior written permission.

**7.**

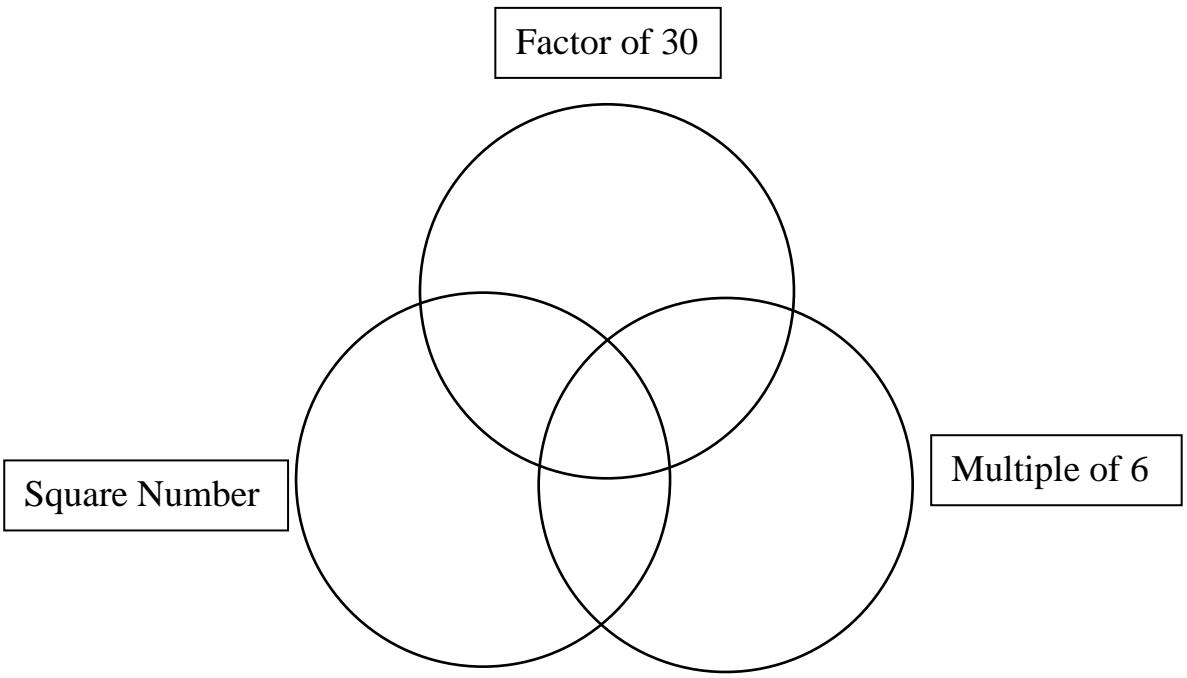

a) Look at the numbers below. Put them in the correct areas of the Venn diagram.

**1 4 6 12 15**

b) Look again at the Venn diagram in **Q7 a)**. Can you think of a number **between 1 and 50** that would go in the **section between the Multiple of 6 and square number** of the Venn diagram? Write your answer in the space below.

_____

Copyright © StirlingTuition.com. No part of this paper may be photocopied, modified or otherwise reproduced without prior written permission.

**8.**

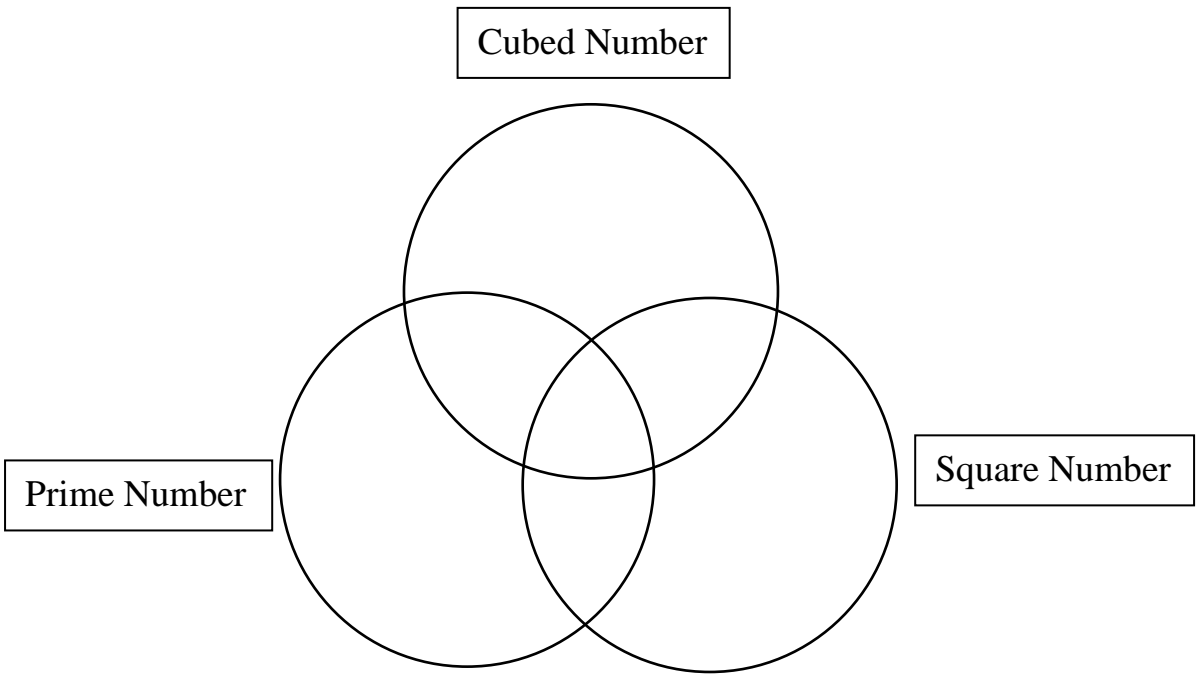

a) Look at the numbers below. Put them in the correct areas of the Venn diagram.

**1 4 8 13 16**

b) Look again at the Venn diagram in **Q8 a)**. Can you think of another number **between 1 and 100** that would go in the **section between Square Number and the Cubed Number** of the Venn diagram? Write your answer in the space below.

_____

Copyright © StirlingTuition.com. No part of this paper may be photocopied, modified or otherwise reproduced without prior written permission.

**9.**

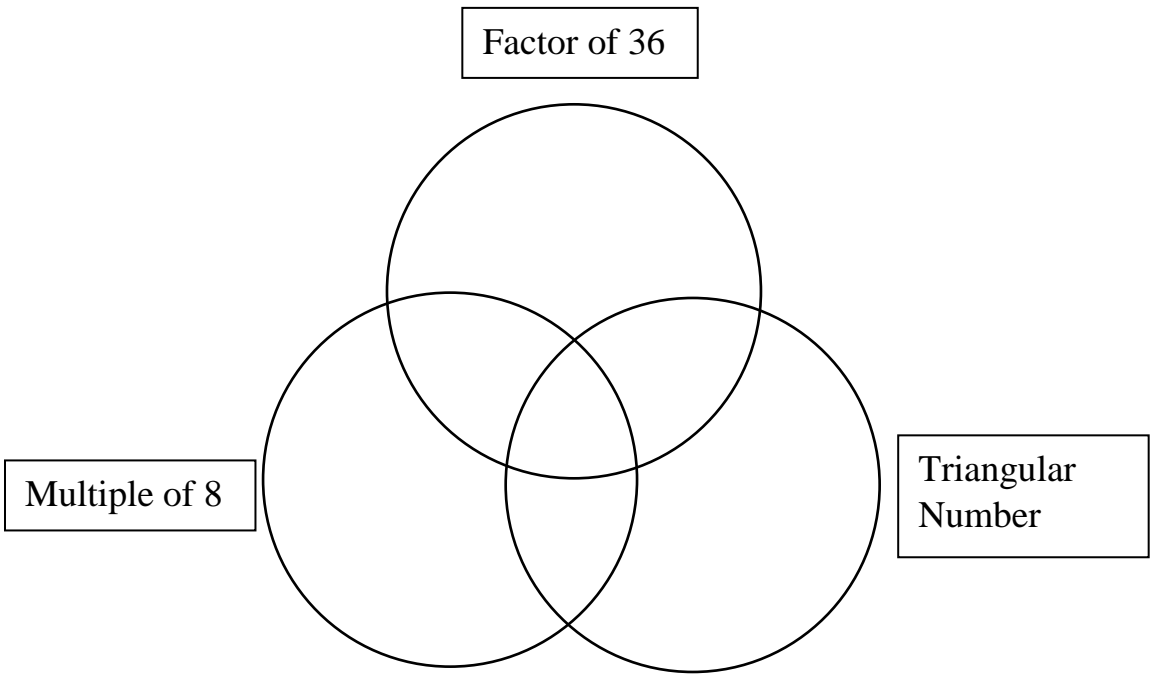

a) Look at the numbers below. Put them in the correct areas of the Venn diagram.

**3 8 12 15 16**

b) Look again at the Venn diagram in **Q9 a)**. Can you think of another number **between 1 and 25** that would go in the **section between Factor of 36 and triangular number** of the Venn diagram? Write your answer in the space below.

_____

Copyright © StirlingTuition.com. No part of this paper may be photocopied, modified or otherwise reproduced without prior written permission.

**10.**

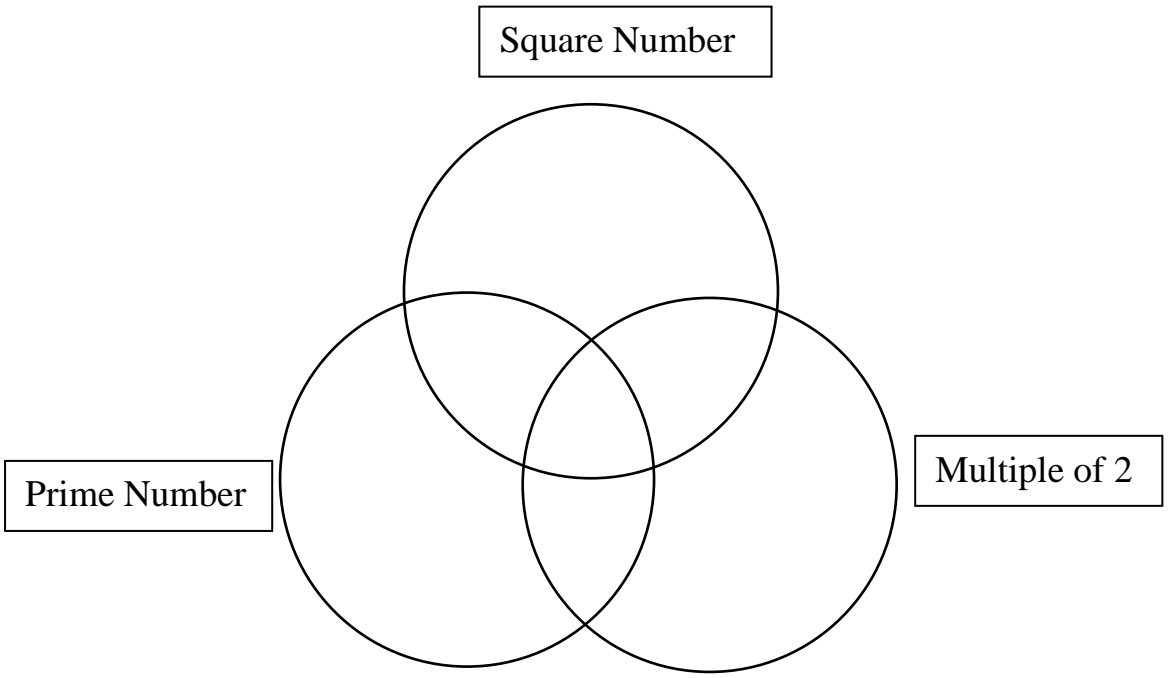

a) Look at the numbers below. Put them in the correct areas of the Venn diagram.

**2 9 15 18 23**

b) Look again at the Venn diagram in **Q10 a)**. Can you think of a number **between 20 and 60** that would go in the **section between square number and Multiple of 2** of the Venn diagram? Write your answer in the space below.

_____

Copyright © StirlingTuition.com. No part of this paper may be photocopied, modified or otherwise reproduced without prior written permission.

**11.**

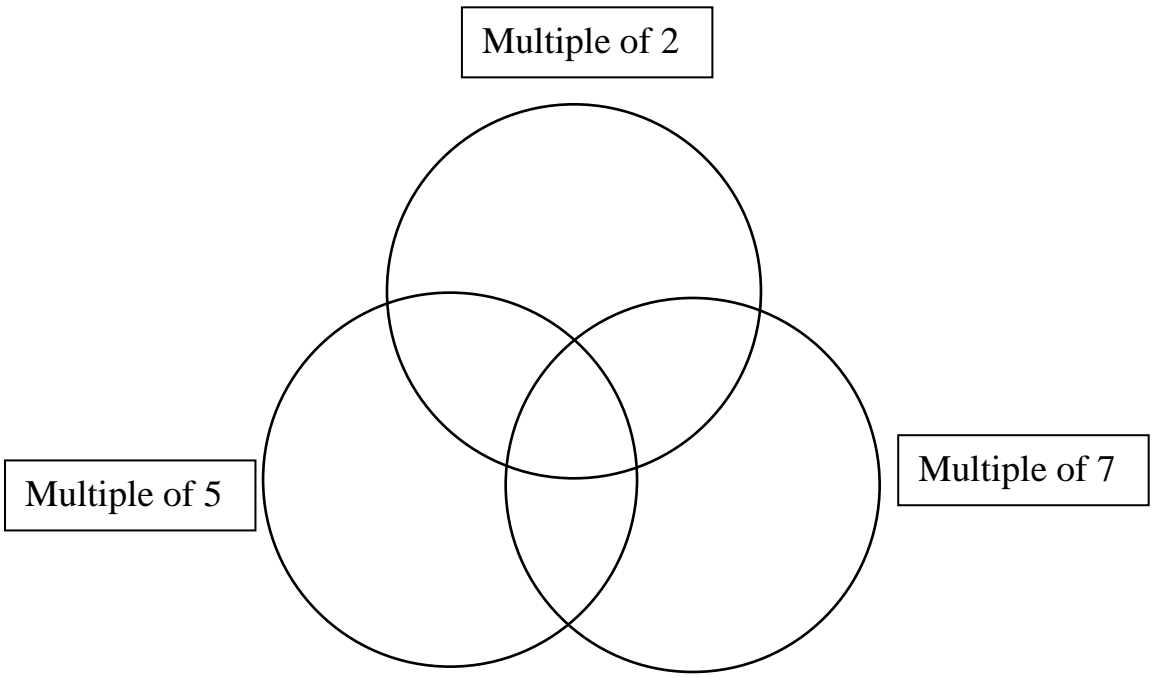

a) Look at the numbers below. Put them in the correct areas of the Venn diagram.

**4 5 10 14 35**

b) Look again at the Venn diagram in **Q11 a)**. Can you think of a number **between 1 and 100** that would go in the **middle section** of the Venn diagram? Write your answer in the space below.

_____

Copyright © StirlingTuition.com. No part of this paper may be photocopied, modified or otherwise reproduced without prior written permission.

**12.**

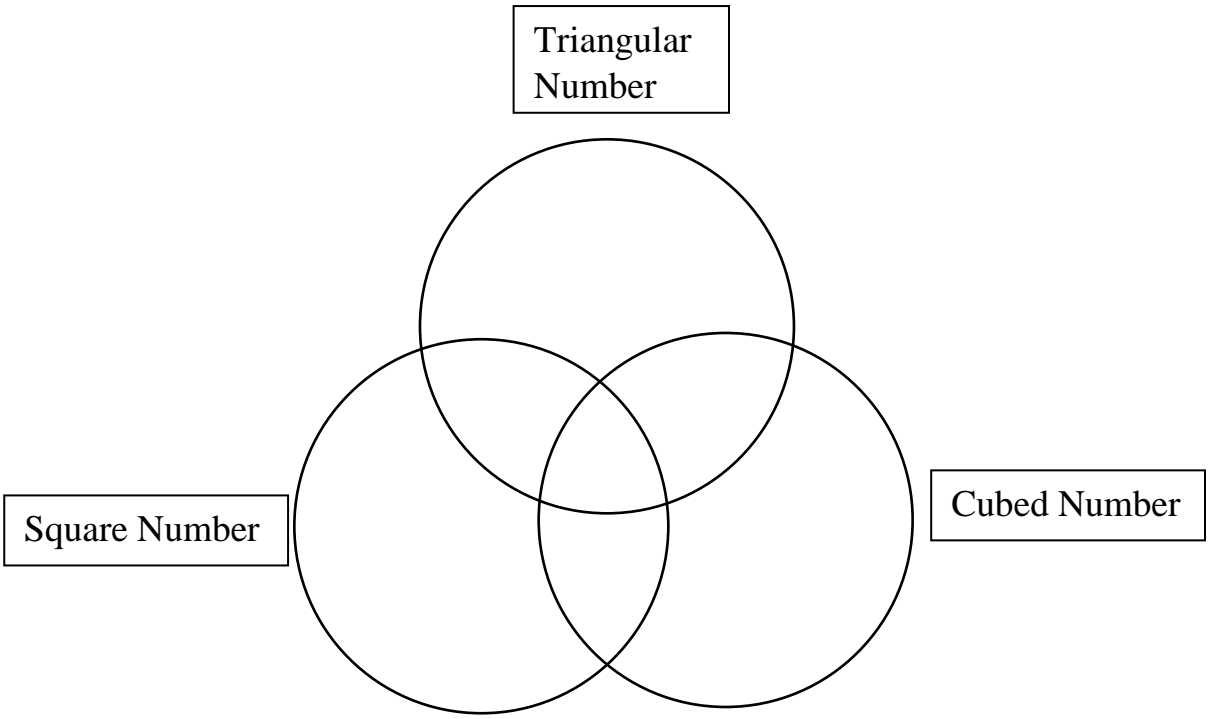

a) Look at the numbers below. Put them in the correct areas of the Venn diagram.

**3 4 8 10 16 27**

b) Look again at the Venn diagram in **Q12 a)**. Can you think of a number **between 1 and 100** that would go in the **middle section** of the Venn diagram? Write your answer in the space below.

_____

Copyright © StirlingTuition.com. No part of this paper may be photocopied, modified or otherwise reproduced without prior written permission.

# Answers

**1. a)**

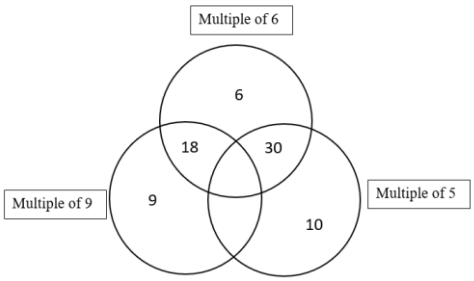


**b) 45**

**2. a)**

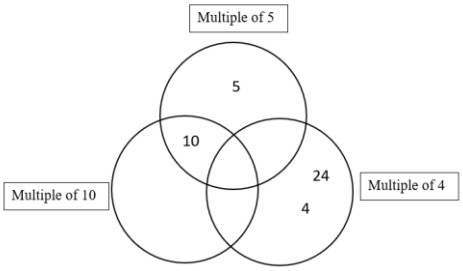


**b) 40**

**3. a)**

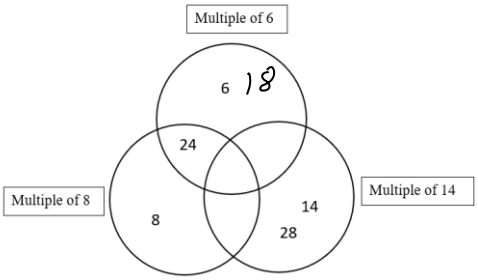


**b) 42**

**4. a)**

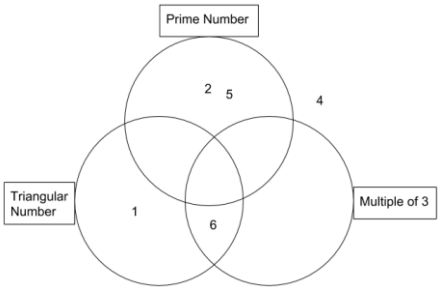


**b) 3**

**5. a)**

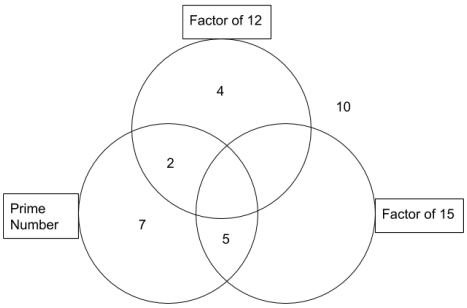


**b) 3**

Copyright © StirlingTuition.com. No part of this paper may be photocopied, modified or otherwise reproduced without prior written permission.

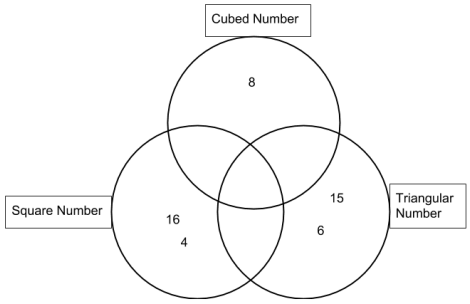


**6. a)** **b) 1**

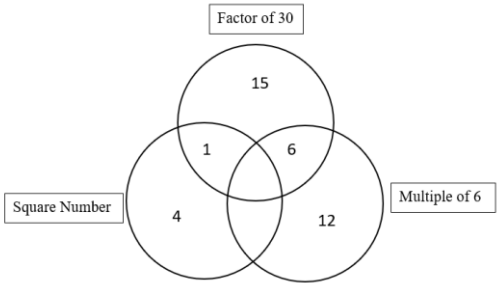


**7. a)** **b) 36**

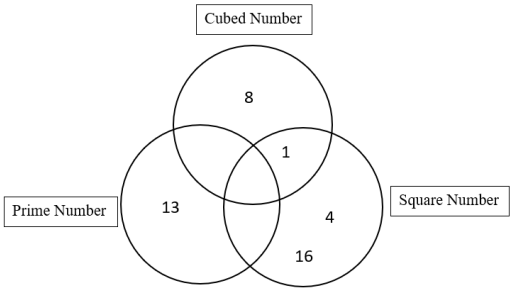


**8. a)** **b) 64**

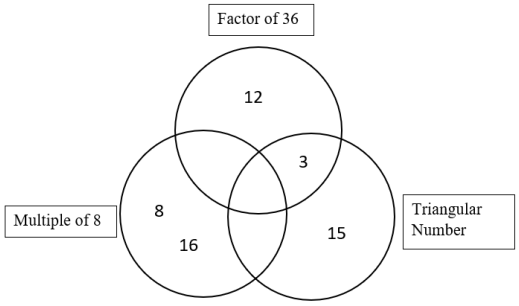


**9. a)** **b) 6**

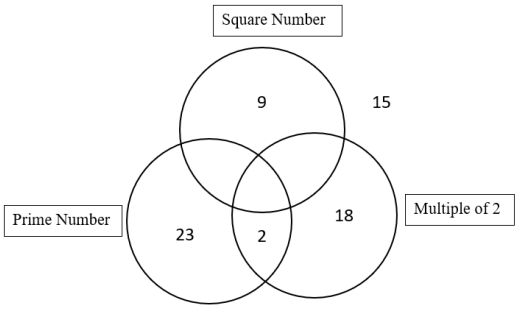


**10.a)** **b) 36**

Copyright © StirlingTuition.com. No part of this paper may be photocopied, modified or otherwise reproduced without prior written permission.

**11.a)**

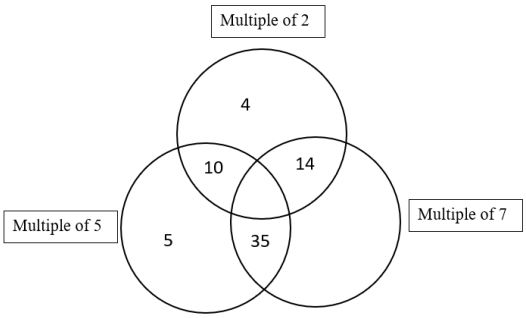


**b) 70**

**12.a)**

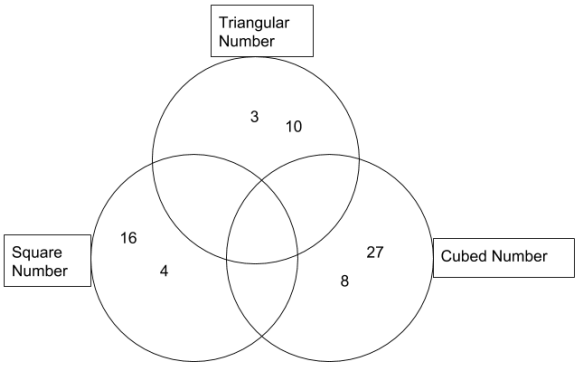


**b) 1**

Copyright © StirlingTuition.com. No part of this paper may be photocopied, modified or otherwise reproduced without prior written permission.