STIRLING TUITION

54 (Adding Angles) Paper 1 Name: _____

1.

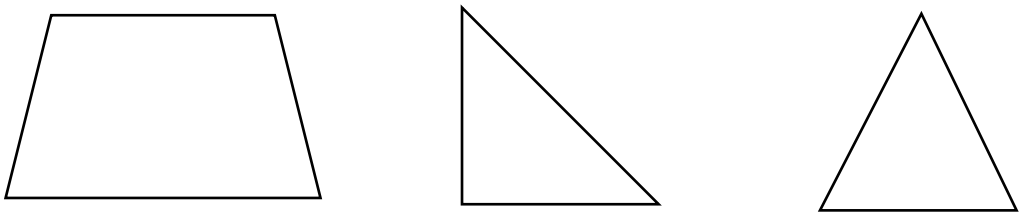

Look at the **3 shapes** below. What is **the total of all the angles** in the **quadrilateral** and in the **two triangles**? Write your answer in the space below.

_____ °

2.

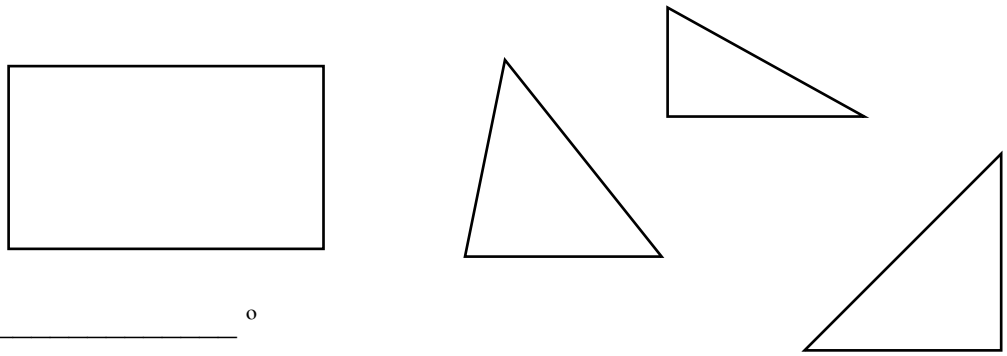

Look at the **4 shapes** below. What is **the total of all the angles** in the **quadrilateral** and in the **three triangles**? Write your answer in the space below.

_____ °

3.

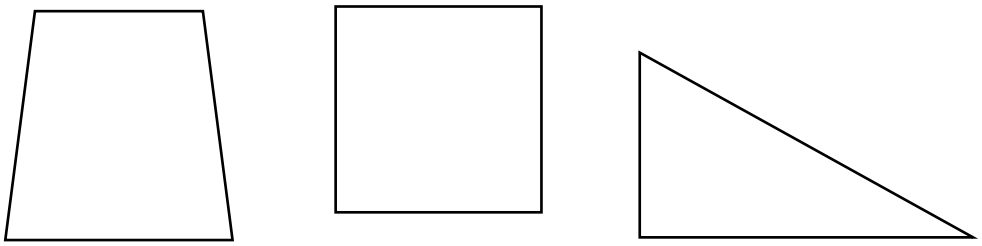

Look at the **3 shapes** below. What is **the total of all the angles** in the two **quadrilaterals** and in the **triangle**? Write your answer in the space below.

_____ °

Copyright © StirlingTuition.com. No part of this paper may be photocopied, modified or otherwise reproduced without prior written permission.

4.

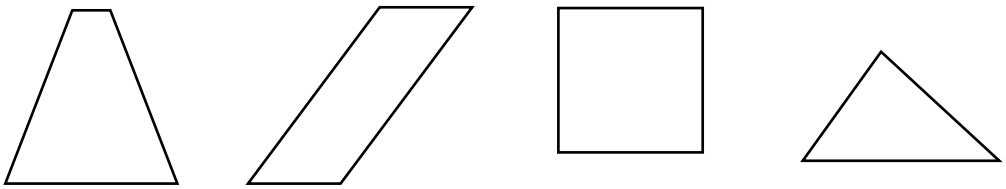

Look at the **4 shapes** below. What is **the total of all the angles** in the **three quadrilaterals** and in the **triangle**? Write your answer in the space below.

_____ o

5.

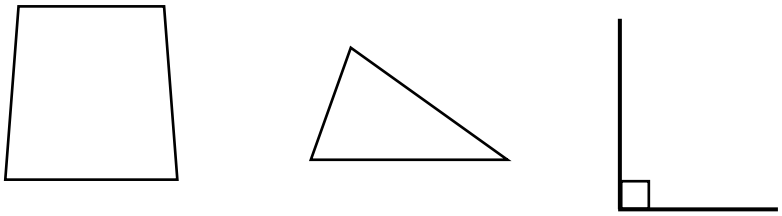

Look at the **3 shapes** below. What is **the total of all the angles** in the **quadrilateral, triangle and the right angle**? Write your answer in the space below.

_____ o

6.

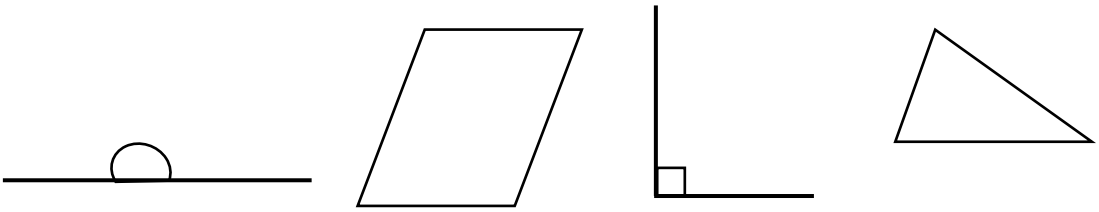

Look at the **4 shapes** below. What is **the total of all the angles** in the **quadrilateral, the triangle, the right angle and the straight line**? Write your answer in the space below.

_____ o

Copyright © StirlingTuition.com. No part of this paper may be photocopied, modified or otherwise reproduced without prior written permission.

7.

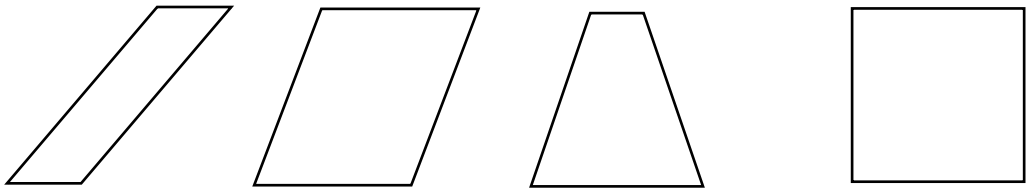

Look at the **4 shapes** below. What is **the total of all the angles** in the four **quadrilaterals**? Write your answer in the space below.

_____ o

8.

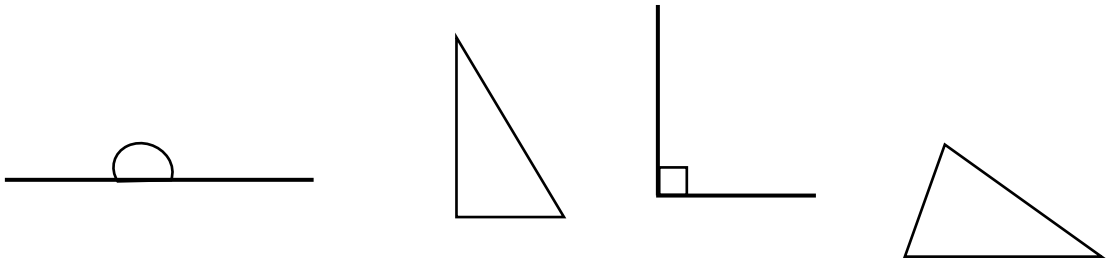

Look at the **4 shapes** below. What is **the total of all the angles** in the two **triangles, the right angle and the straight line**? Write your answer in the space below.

_____ o

9.

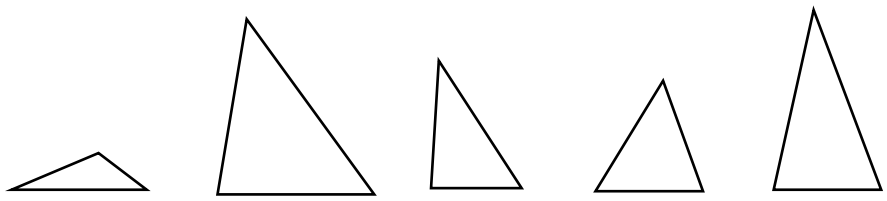

Look at the **5 shapes** below. What is **the total of all the angles** in the 5 **triangles**? Write your answer in the space below.

_____ o

Copyright © StirlingTuition.com. No part of this paper may be photocopied, modified or otherwise reproduced without prior written permission.

10.

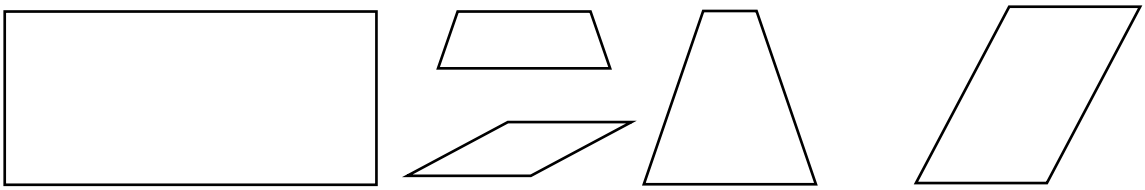

Look at the **5 shapes** below. What is **the total of all the angles** in the five **quadrilaterals**? Write your answer in the space below.

_____ o

11.

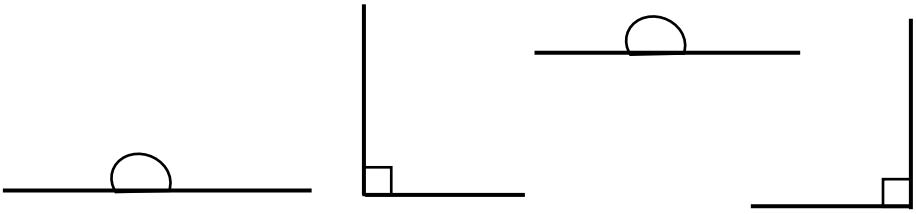

Look at the **4 shapes** below. What is **the total of all the angles** in the two **right angles and the two straight lines**? Write your answer in the space below.

_____ o

12.

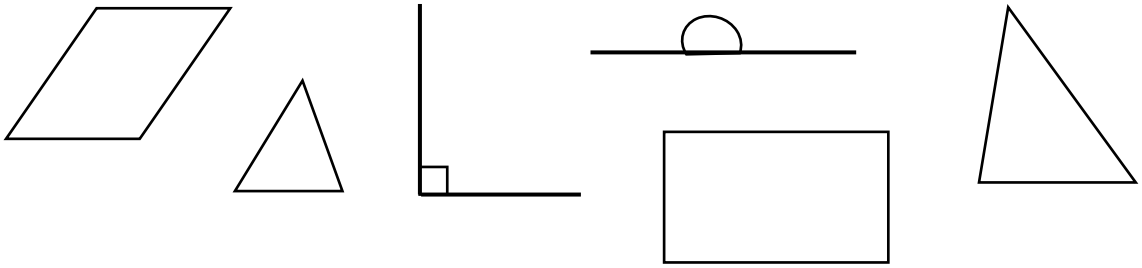

Look at the **6 shapes** below. What is **the total of all the angles** in the two **quadrilaterals, the two triangles the right angle and the straight line?** Write your answer in the space below.

_____ o

Copyright © StirlingTuition.com. No part of this paper may be photocopied, modified or otherwise reproduced without prior written permission.

Answers

1. 720
2. 900
3. 900
4. 1260
5. 630
6. 810
7. 1440
8. 630
9. 900
10. 1800
11. 540
12. 1350

Copyright © StirlingTuition.com. No part of this paper may be photocopied, modified or otherwise reproduced without prior written permission.