STIRLING TUITION

Q1 (Percentage shaded) Day 57 Name: _____

1.

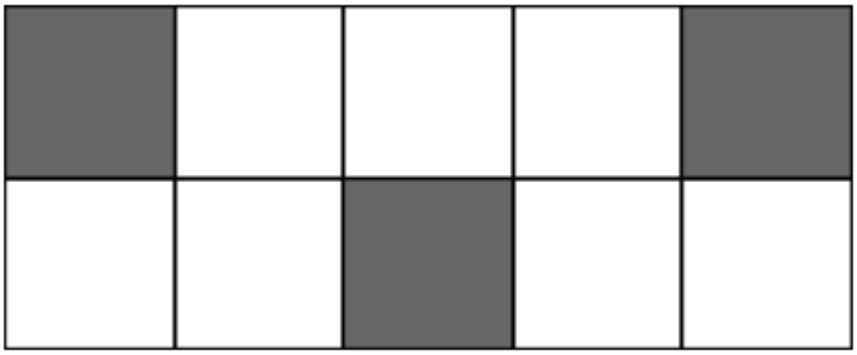

Look at the grid below.

What **percentage** of the grid is **shaded**? Write your answer in the space below.

_____ %

2.

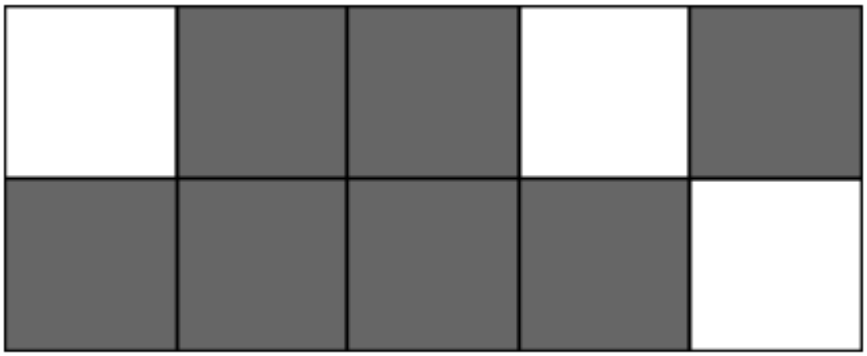

Look at the grid below.

What **percentage** of the grid is **shaded**? Write your answer in the space below.

_____ %

Copyright © StirlingTuition.com. No part of this paper may be photocopied, modified or otherwise reproduced without prior written permission.

3.

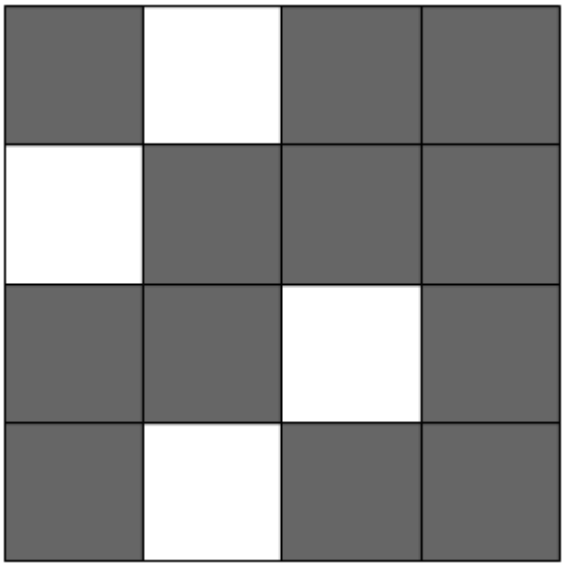

Look at the grid below.

What **percentage** of the grid is **shaded**? Write your answer in the space below.

_____ %

4.

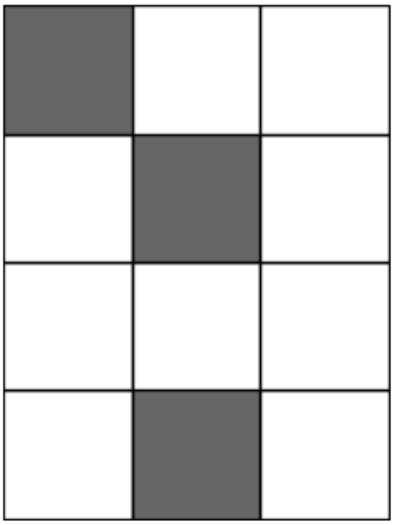

Look at the grid below.

What **percentage** of the grid is **shaded**? Write your answer in the space below.

_____ %

Copyright © StirlingTuition.com. No part of this paper may be photocopied, modified or otherwise reproduced without prior written permission.

5.

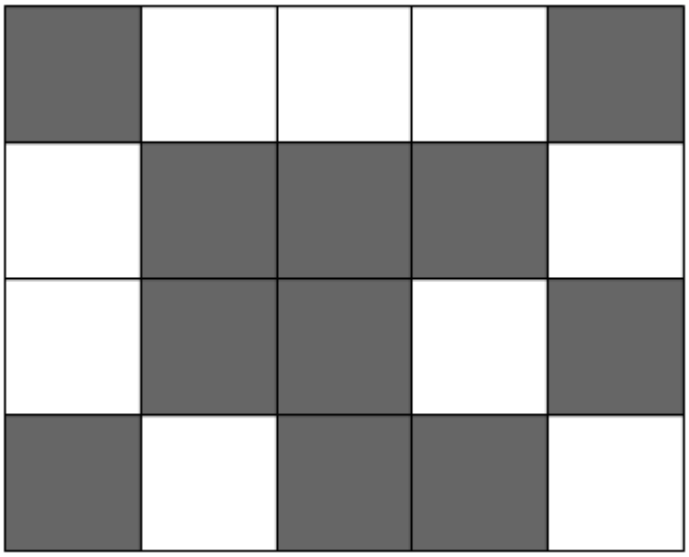

Look at the grid below.

What **percentage** of the grid is **shaded**? Write your answer in the space below.

_____ %

6.

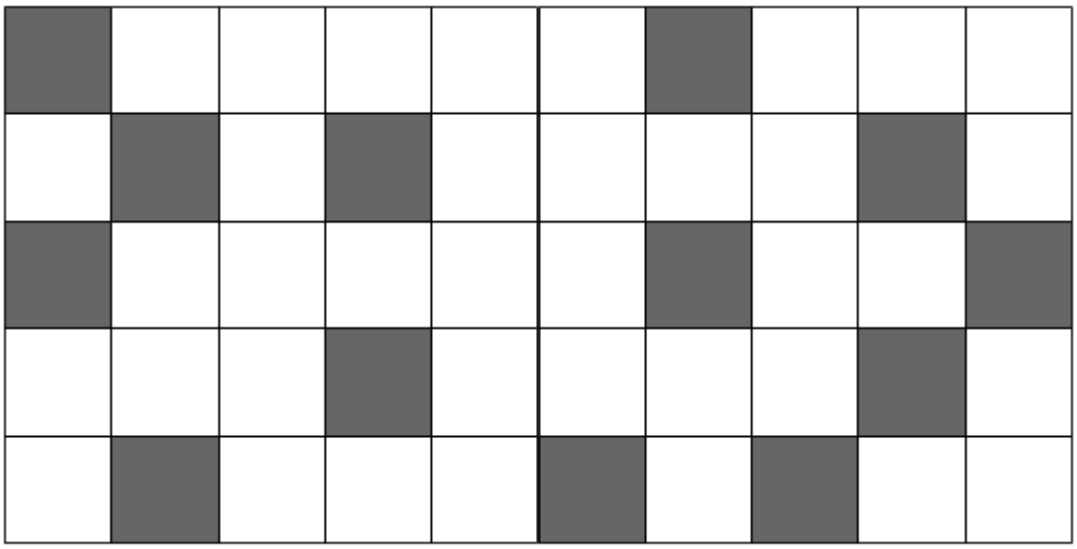

Look at the grid below.

What **percentage** of the grid is **shaded**? Write your answer in the space below.

_____ %

Copyright © StirlingTuition.com. No part of this paper may be photocopied, modified or otherwise reproduced without prior written permission.

7.

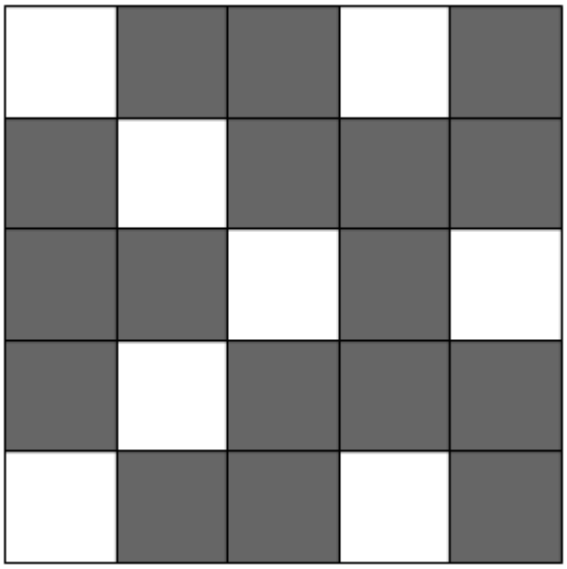

Look at the grid below.

What **percentage** of the grid is **shaded**? Write your answer in the space below.

_____ %

8.

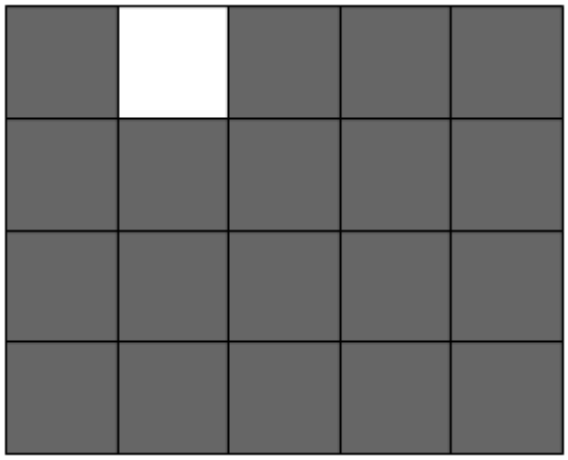

Look at the grid below.

What **percentage** of the grid is **shaded**? Write your answer in the space below.

_____ %

Copyright © StirlingTuition.com. No part of this paper may be photocopied, modified or otherwise reproduced without prior written permission.

9.

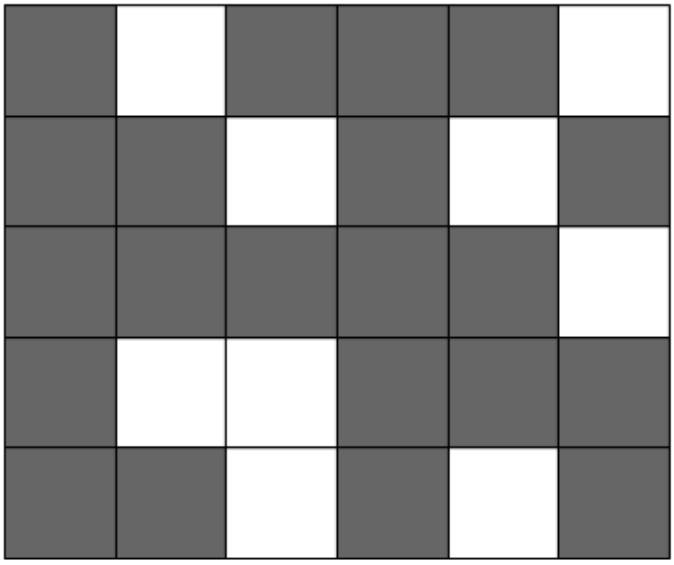

Look at the grid below.

What **percentage** of the grid is **shaded**? Write your answer in the space below.

_____ %

10.

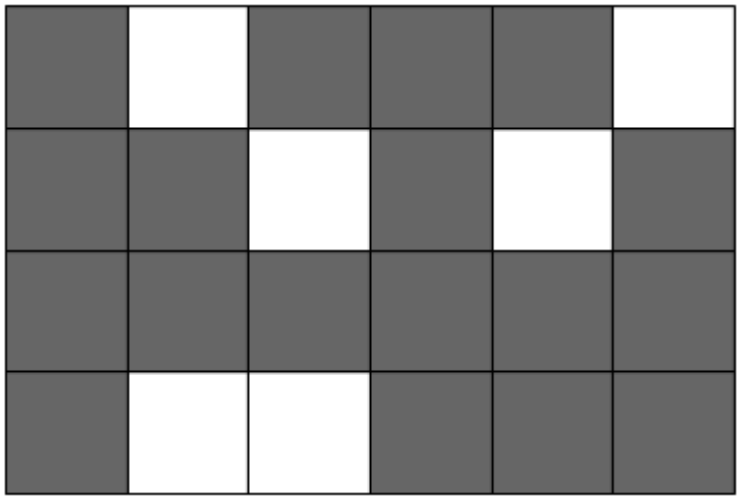

Look at the grid below.

What **percentage** of the grid is **shaded**? Write your answer in the space below.

_____ %

Copyright © StirlingTuition.com. No part of this paper may be photocopied, modified or otherwise reproduced without prior written permission.

11.

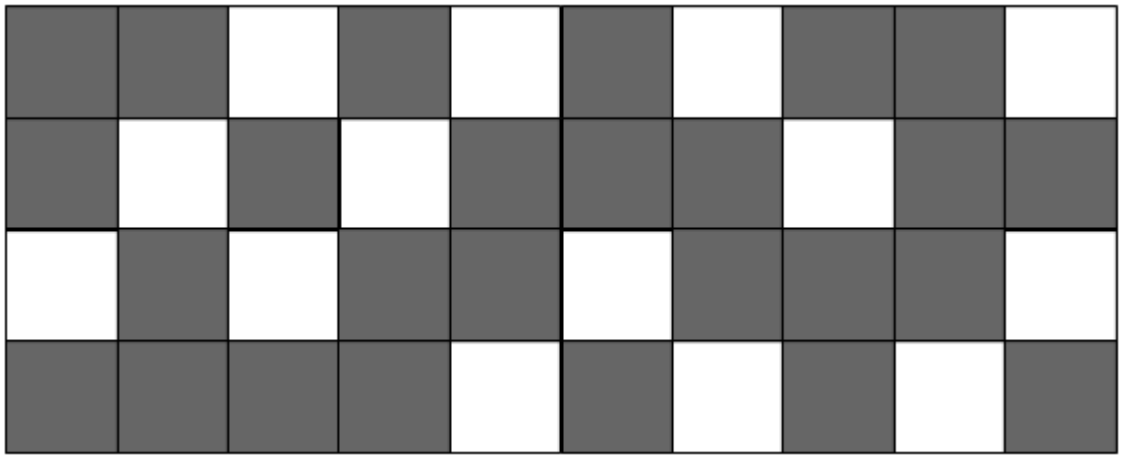

Look at the grid below.

What **percentage** of the grid is **shaded**? Write your answer in the space below.

_____ %

12.

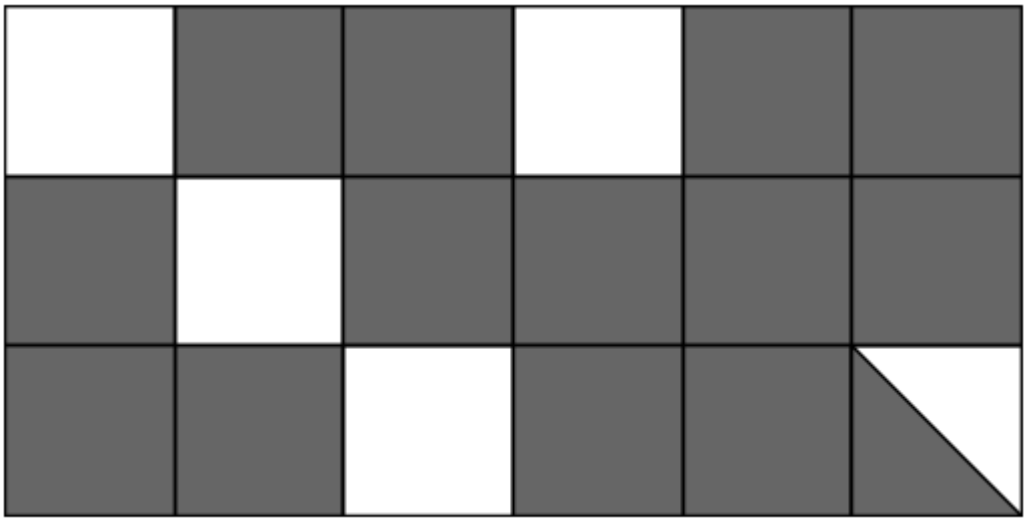

Look at the grid below.

What **percentage** of the grid is **shaded**? Write your answer in the space below.

_____ %

Copyright © StirlingTuition.com. No part of this paper may be photocopied, modified or otherwise reproduced without prior written permission.

Answers

1. 30
2. 70
3. 75
4. 25
5. 55
6. 26
7. 68
8. 95
9. 70
10. 75
11. 65
12. 75

Copyright © StirlingTuition.com. No part of this paper may be photocopied, modified or otherwise reproduced without prior written permission.